math Antics Exercises

Name:

Date:

Decimal Place Value

1 Fill in the blank.

The symbol that seperates the whole number places from the decimal places is called the _____ .

2

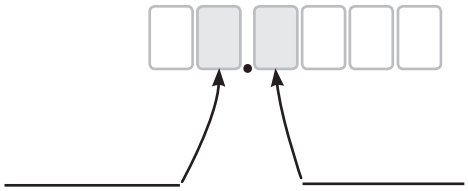

Name the number places:

3

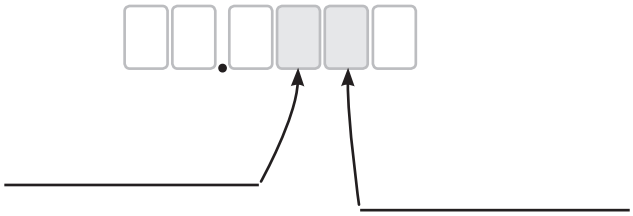

Name the number places:

4 What is the place value of the digit '3' in this number?

1.375

5 What is the place value of the digit '7' in this number?

25.07

6 What is the place value of the digit '8' in this number?

0.2489

7 Write this number in expanded form:

25.36

8 Write this number in expanded form:

7.425

© 2016 Math Plus Motion, LLC

math Antics Exercises

Name:

Date:

Decimal Place Value

1 Fill in the blank.

The symbol that seperates the whole number places from the decimal places is called the decimal point.

2

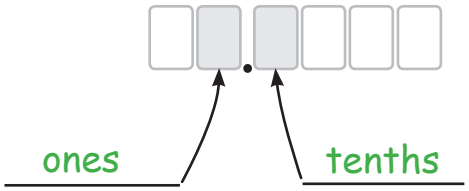

Name the number places:

3

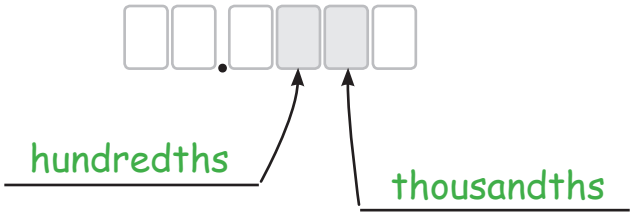

Name the number places:

4 What is the place value of the digit '3' in this number?

1.375

because the 3 is in the 'tenths place'
it represents three tenths (3 × 1/10)
so its place value is:

$\frac{3}{10}$

5 What is the place value of the digit '7' in this number?

25.07

because the 7 is in the 'hundredths place'
it represents seven hundredths (7 × 1/100)
so its place value is:

$\frac{7}{100}$

6 What is the place value of the digit '8' in this number?

0.2489

because the 8 is in the 'thousandths place'
it represents eight thousandths (8 × 1/1000)
so its place value is:

$\frac{8}{1000}$

7 Write this number in expanded form:

25.36

$$20 + 5 + \frac{3}{10} + \frac{6}{100}$$

8 Write this number in expanded form:

7.425

$$7 + \frac{4}{10} + \frac{2}{100} + \frac{5}{1000}$$

See Video for step-by-step solutions to each problem.

© 2016 Math Plus Motion, LLC

math Antics Worksheets

Name:

Date:

Identifying Decimal Number Places

NS-DPV 1

Instructions: Use your knowledge of number place names to identify the digits asked for in each problem below.

1 34.285

What digit is in the tens place? 3

What digit is in the tenths place? 2

2 1.067

What digit is in the tenths place? ..... ____

What digit is in the hundredths place? ..... ____

3 410.528

What digit is in the tenths place? ..... ____

What digit is in the thousandths place? ..... ____

4 3.74195

What digit is in the hundredths place? ..... ____

What digit is in the ten-thousandths place? ..... ____

5 52.37486

What digit is in the tenths place? ..... ____

What digit is in the hundred-thousandths place? ..... ____

6 196.7258

What digit is in the hundreds place? ..... ____

What digit is in the hundredths place? ..... ____

7 7.439185

What digit is in the ones place? ..... ____

What digit is in the millionths place? ..... ____

© 2016 Math Plus Motion, LLC

math Antics Worksheets

Name:

Date:

Invisible Decimal Number Places

NS-DPV 2

Instructions: Number places are usually invisible, so you need to be able to identify the digits they contain even when they are not shown. For each multi-digit number below, circle the digit that is in the number place listed.

1. tenths place
   42.35
2. thousandths place
   521.849
3. ones place
   43.20675
4. hundreds place
   8,461.250
5. hundredth place
   789.520
6. tens place
   12.059438
7. tenths place
   745.6
8. ten-thousandths place
   54.16925
9. hundreds place
   2,310.5794
10. millionths place
    843.010854
11. hundredths place
    6,351.33
12. hundred-thousandths place
    5,106.3007824
13. thousandths place
    1.15627886
14. ones place
    42.626
15. thousands place
    9,426.37294218
16. tenths place
    3.63280207

© 2016 Math Plus Motion, LLC

math Antics Worksheets

Name:

Date:

Place Value with Decimals

NS-DPV 3

Instructions: Remember that a digit's place determines its value as you answer the questions below.

1. What is the place value of the digit '2' in this number?
   16.275 — $\frac{2}{10}$

2. What is the place value of the digit '4' in this number?
   3.141 — $\frac{4}{100}$

3. What is the place value of the digit '9' in this number?
   350.97 — _____

4. What is the place value of the digit '7' in this number?
   75.8 — _____

5. What is the place value of the digit '1' in this number?
   0.73194 — _____

6. What is the place value of the digit '8' in this number?
   5.2814 — _____

7. What is the place value of the digit '3' in this number?
   1,350.76 — _____

8. What is the place value of the digit '7' in this number?
   50.328716 — _____

9. What is the place value of the digit '5' in this number?
   24.5003 — _____

10. What is the place value of the digit '9' in this number?
    9,342.12 — _____

11. What is the place value of the digit '4' in this number?
    10.0472 — _____

12. What is the place value of the digit '5' in this number?
    12.938657 — _____

13. What is the place value of the digit '8' in this number?
    178.53 — _____

14. What is the place value of the digit '6' in this number?
    29.168 — _____

© 2016 Math Plus Motion, LLC

math Antics Worksheets

Name:

Date:

Expanded Form with Decimals

NS-DPV 4

Instructions: Use what you learned in the video to write these numbers in expanded form.

1. 153.427 $100 + 50 + 3 + \frac{4}{10} + \frac{2}{100} + \frac{7}{1,000}$
2. 24.75
3. 5.609
4. 0.1234
5. 5,822.3
6. 39.054
7. 604.855
8. 9.83924
9. 0.202
10. 550.346
11. 0.05203
12. 473.625

© 2016 Math Plus Motion, LLC

math Antics Worksheets

Name:

Date:

Identifying Decimal Number Places

NS-DPV 1

Instructions: Use your knowledge of number place names to identify the digits asked for in each problem below.

1 34.285

What digit is in the tens place? 3

What digit is in the tenths place? 2

2 1.067

What digit is in the tenths place? 0

What digit is in the hundredths place? 6

3 410.528

What digit is in the tenths place? 5

What digit is in the thousandths place? 8

4 3.74195

What digit is in the hundredths place? 4

What digit is in the ten-thousandths place? 9

5 52.37486

What digit is in the tenths place? 3

What digit is in the hundred-thousandths place? 6

6 196.7258

What digit is in the hundreds place? 1

What digit is in the hundredths place? 2

7 7.439185

What digit is in the ones place? 7

What digit is in the millionths place? 5

© 2016 Math Plus Motion, LLC

math Antics Worksheets

Name:

Date:

Invisible Decimal Number Places

NS-DPV 2

Instructions: Number places are usually invisible, so you need to be able to identify the digits they contain even when they are not shown. For each multi-digit number below, circle the digit that is in the number place listed.

1. tenths place
   42.35
2. thousandths place
   521.849
3. ones place
   43.20675
4. hundreds place
   8,461.250
5. hundredth place
   789.520
6. tens place
   12.059438
7. tenths place
   745.6
8. ten-thousandths place
   54.16925
9. hundreds place
   2,310.5794
10. millionths place
    843.010854
11. hundredths place
    6,351.33
12. hundred-thousandths place
    5,106.3007824
13. thousandths place
    1.156 27886
14. ones place
    42.626
15. thousands place
    9,426.37294218
16. tenths place
    3.63280207

© 2016 Math Plus Motion, LLC

math Antics Worksheets

Name:

Date:

Place Value with Decimals

NS-DPV 3

Instructions: Remember that a digit's place determines its value as you answer the questions below.

1. What is the place value of the digit '2' in this number?
   16.275 — $\frac{2}{10}$

2. What is the place value of the digit '4' in this number?
   3.141 — $\frac{4}{100}$

3. What is the place value of the digit '9' in this number?
   350.97 — $\frac{9}{10}$

4. What is the place value of the digit '7' in this number?
   75.8 — 70

5. What is the place value of the digit '1' in this number?
   0.73194 — $\frac{1}{1,000}$

6. What is the place value of the digit '8' in this number?
   5.2814 — $\frac{8}{100}$

7. What is the place value of the digit '3' in this number?
   1,350.76 — 300

8. What is the place value of the digit '7' in this number?
   50.328716 — $\frac{7}{10,000}$

9. What is the place value of the digit '5' in this number?
   24.5003 — $\frac{5}{10}$

10. What is the place value of the digit '9' in this number?
    9,342.12 — 9,000

11. What is the place value of the digit '4' in this number?
    10.0472 — $\frac{4}{100}$

12. What is the place value of the digit '5' in this number?
    12.938657 — $\frac{5}{100,000}$

13. What is the place value of the digit '8' in this number?
    178.53 — 8

14. What is the place value of the digit '6' in this number?
    29.168 — $\frac{6}{100}$

© 2016 Math Plus Motion, LLC

math Antics Worksheets

Name:

Date:

Expanded Form with Decimals

NS-DPV 4

Instructions: Use what you learned in the video to write these numbers in expanded form.

1. 153.427 — $100 + 50 + 3 + \frac{4}{10} + \frac{2}{100} + \frac{7}{1,000}$
2. 24.75 — $20 + 4 + \frac{7}{10} + \frac{5}{100}$
3. 5.609 — $5 + \frac{6}{10} + \frac{9}{1,000}$
4. 0.1234 — $\frac{1}{10} + \frac{2}{100} + \frac{3}{1,000} + \frac{4}{10,000}$
5. 5,822.3 — $5,000 + 800 + 20 + 2 + \frac{3}{10}$
6. 39.054 — $30 + 9 + \frac{5}{100} + \frac{4}{1,000}$
7. 604.855 — $600 + 4 + \frac{8}{10} + \frac{5}{100} + \frac{5}{1,000}$
8. 9.83924 — $9 + \frac{8}{10} + \frac{3}{100} + \frac{9}{1,000} + \frac{2}{10,000} + \frac{4}{100,000}$
9. 0.202 — $\frac{2}{10} + \frac{2}{1,000}$
10. 550.346 — $500 + 50 + \frac{3}{10} + \frac{4}{100} + \frac{6}{1,000}$
11. 0.05203 — $\frac{5}{100} + \frac{2}{1,000} + \frac{3}{100,000}$
12. 473.625 — $400 + 70 + 3 + \frac{6}{10} + \frac{2}{100} + \frac{5}{1,000}$

© 2016 Math Plus Motion, LLC