math Antics Worksheets

Name:

Date:

Finding the Volume of Rectangular Prisms

G-VOL 1

Instructions: Find the volume of each rectangular prism by multiplying the area of the 'base' times the length the base has been extended. (Don't forget about the units!)

1

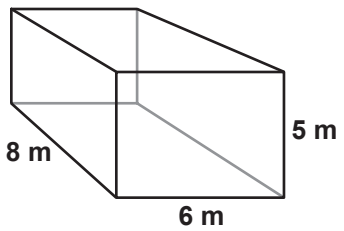

Area of Base = 5 × 6 = 30 m^2

Volume = 30 m^2 × 8 m = 240 m^3

2

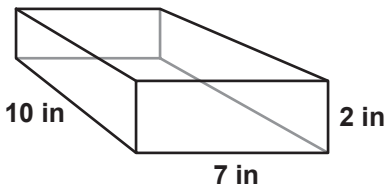

3

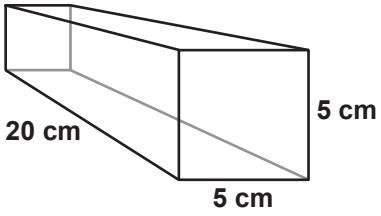

4

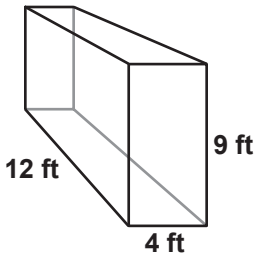

5

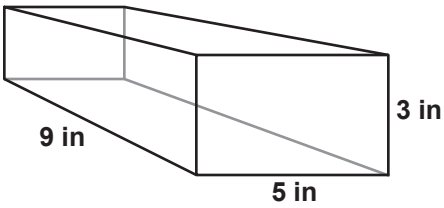

6

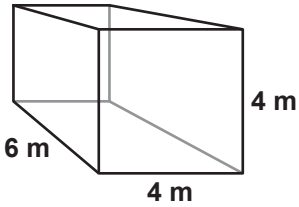

© 2016 Math Plus Motion, LLC

math Antics Worksheets

Name:

Date:

Finding the Volume of Triangular Prisms

G-VOL 2

Instructions: Find the volume of each triangular prism by multiplying the area of the 'base' times the length the base has been extended. (Don't forget about the units!)

1

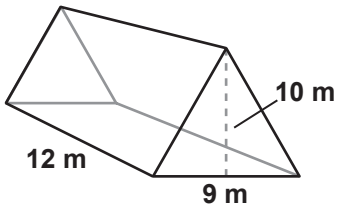

2

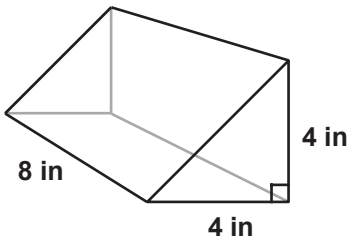

$$\text{Area of Base} = \frac{1}{2}(9 \times 10) = \frac{90}{2} = 45\ m^2$$

$$\text{Volume} = 45\ m^2 \times 12\ m = 540\ m^3$$

3

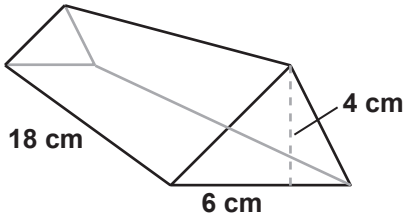

4

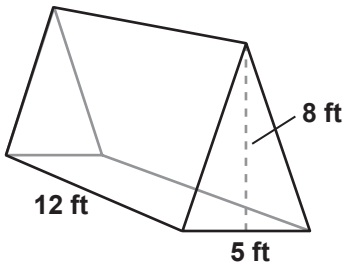

5

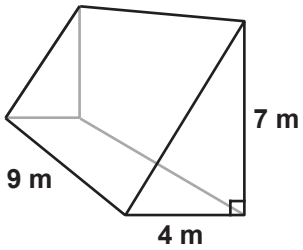

6

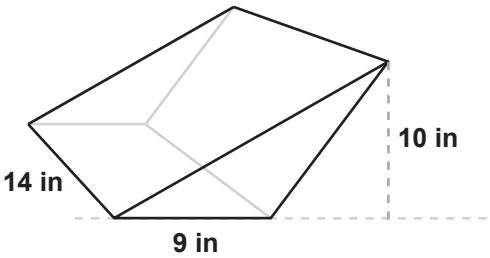

© 2016 Math Plus Motion, LLC

math Antics Worksheets

Name:

Date:

Finding the Volume of Cylinders

G-VOL 3

Instructions: Find the volume of each cylinder by multiplying the area of the 'base' times the length the base has been extended. (Use 3.14 for Pi and don't forget about the units!)

1

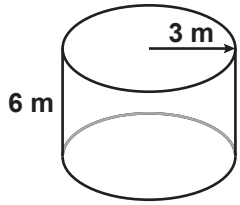

Area of Base $= \pi \times (3\text{ m})^2 = 3.14 \times 9\text{ m}^2$

$= 28.26\text{ m}^2$

$V = 28.26\text{ m}^2 \times 6\text{ m} = 169.56\text{ m}^3$

2

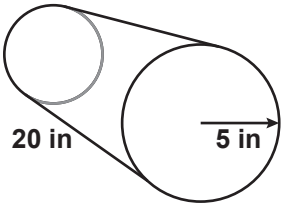

3

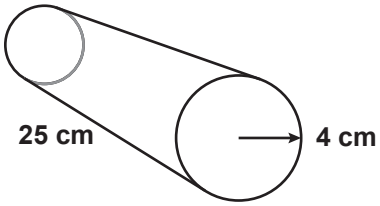

4

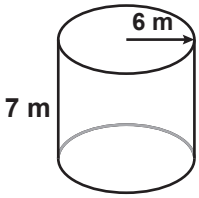

5

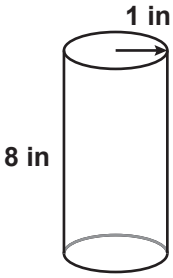

6

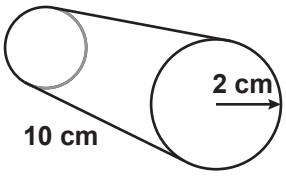

© 2016 Math Plus Motion, LLC

math Antics Worksheets

Name:

Date:

Finding the Volume of Spheres and Cones - Set 1

G-VOL 4

Instructions: Find the volume of each sphere or cone using the formulas given. (Use 3.14 for Pi, round answers to two decimal places, and don't forget about the units!)

Formula for a Sphere

$$\text{Volume} = \frac{4}{3} \times \pi \times r^3$$

Formula for a Cone

$$\text{Volume} = \frac{1}{3} \times h \times \pi \times r^2$$

1

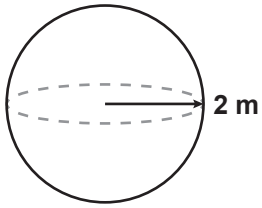

$$V = \frac{4}{3} \times 3.14 \times (2 \times 2 \times 2)\ m^3$$

$$= \frac{4 \times 25.12\ m^3}{3} = 33.49\ m^3$$

2

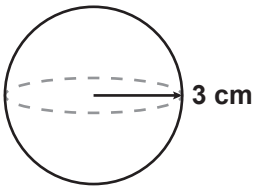

3

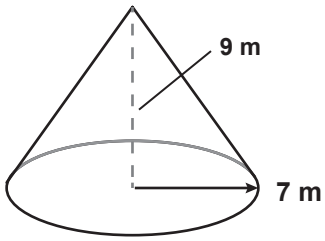

4

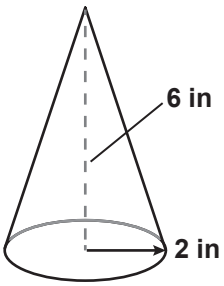

5

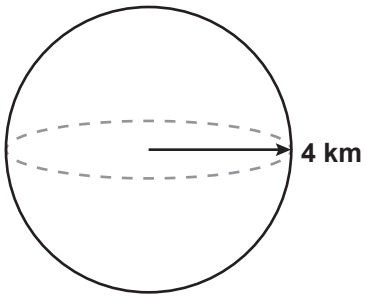

© 2016 Math Plus Motion, LLC

math Antics Worksheets

Name:

Date:

Finding the Volume of Spheres and Cones - Set 2

G-VOL 5

Instructions: Find the volume of each sphere or cone using the formulas given. (Use 3.14 for Pi, round answers to two decimal places, and don't forget about the units!)

Formula for a Sphere

$$\text{Volume} = \frac{4}{3} \times \pi \times r^3$$

Formula for a Cone

$$\text{Volume} = \frac{1}{3} \times h \times \pi \times r^2$$

1

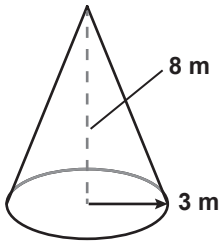

$$V = \frac{1}{3} \times 8\text{ m} \times 3.14 \times (3 \times 3)\text{ m}^2$$

$$= 2.67\text{ m} \times 28.26\text{ m}^2 = 75.45\text{ m}^3$$

2

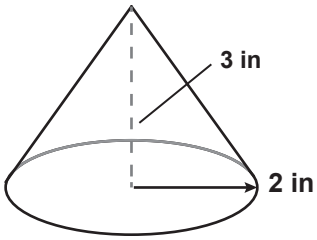

3

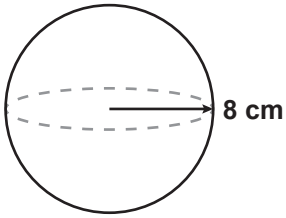

4

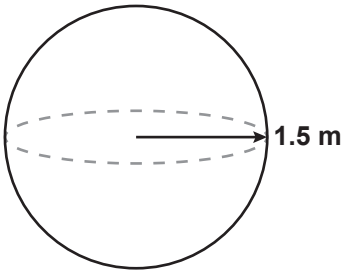

5

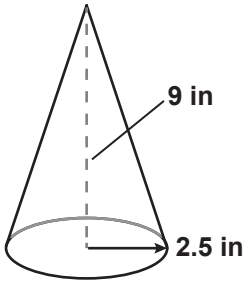

© 2016 Math Plus Motion, LLC