math Antics Worksheets

Name:

Date:

Finding the Perimeter of Triangles

G-PER 1

Instructions: Find the perimeter of each triangle by adding up the lengths of it's three sides. Don't forget your units!

1

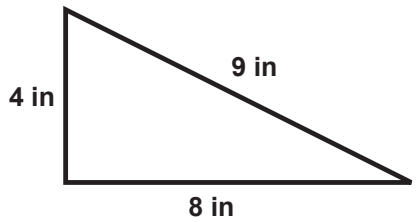

8 + 9 + 4 = 21 in

2

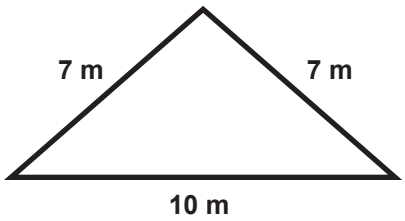

3

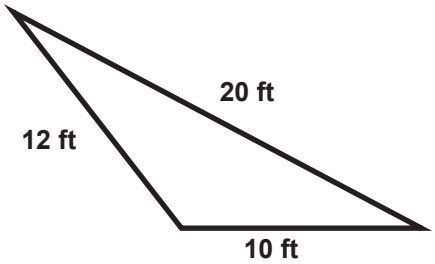

4

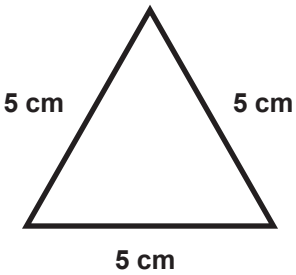

5

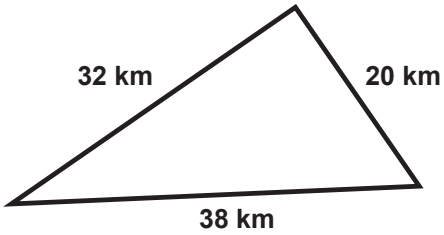

6

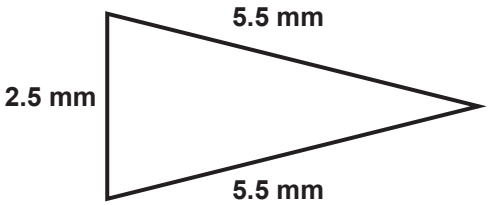

© 2014 Math Plus Motion, LLC

math Antics Worksheets

Name:

Date:

Finding the Perimeter of Rectangles

G-PER 2

Instructions: Find the perimeter of each rectangle by adding up the lengths of it's four sides. Remember that you can add the sides in any order you want to. Don't forget your units!

1

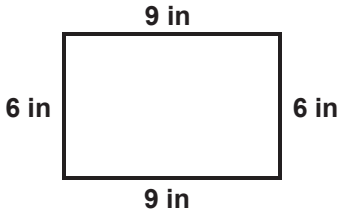

9 + 9 = 18

6 + 6 = 12

$$\begin{array}{r} {}^{1}\,18 \\ +\ 12 \\ \hline 30 \text{ in} \end{array}$$

2

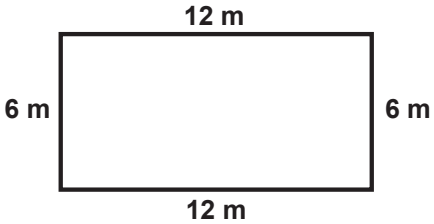

3

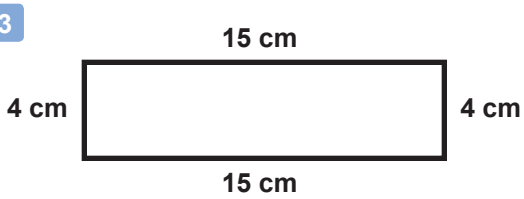

4

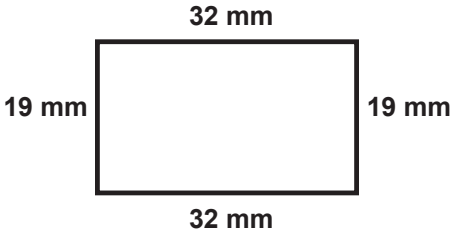

5

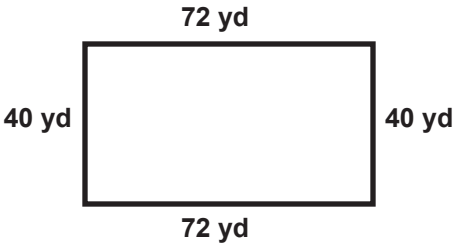

6

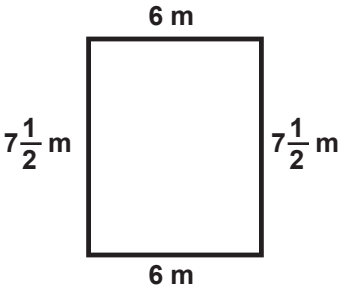

© 2014 Math Plus Motion, LLC

math Antics Worksheets

Name:

Date:

Finding the Perimeter of Polygons

G-PER 3

Instructions: Find the perimeter of each polygon by adding up the lengths of all of it's sides. You can add the sides in any order you want to. Don't forget your units!

1

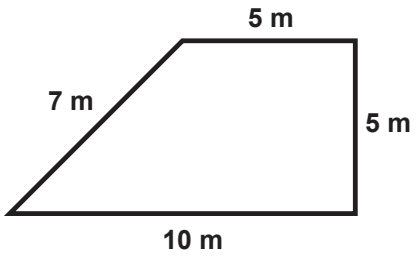

5 + 5 + 10 +7 = 27 m

2

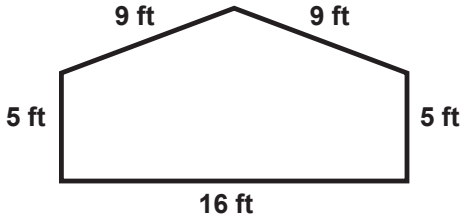

3

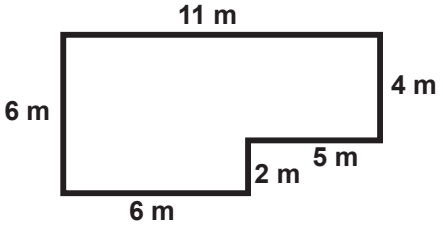

4

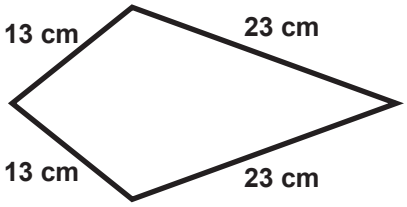

5

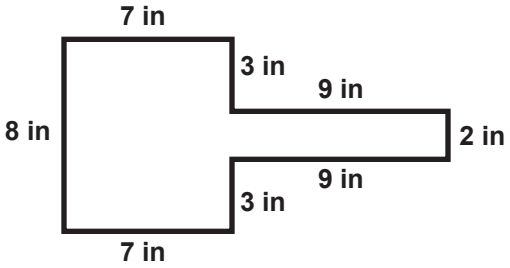

6

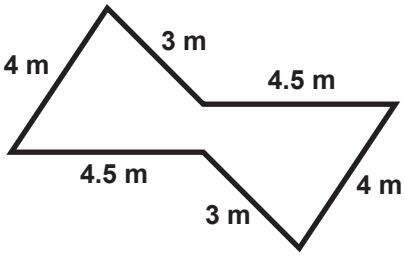

© 2014 Math Plus Motion, LLC

math Antics Worksheets

Name:

Date:

Finding the Perimeter of Regular Polygons

G-PER 4

Instructions: Find the perimeter of each **regular** polygon by adding up the lengths of all it's sides. Since these are regular polygons, <u>use multiplication as a shortcut</u>. Don't forget your units!

1

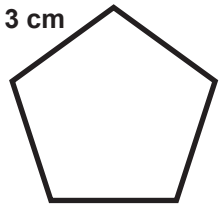

5 equal sides, 3 cm per side

5 × 3 = 15 cm

2

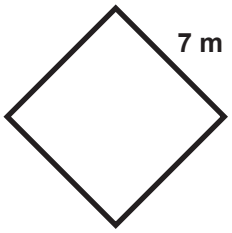

3

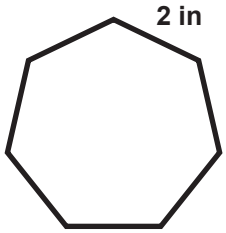

4

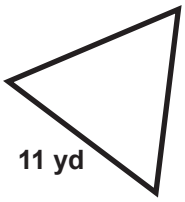

5

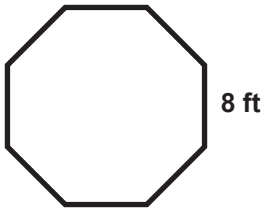

6

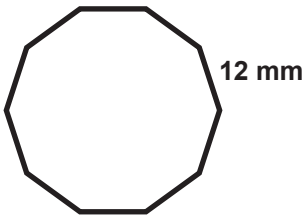

© 2014 Math Plus Motion, LLC

math Antics Worksheets

Name:

Date:

Using the Perimeter to Find a Missing Side

G-PER 5

Instructions: Use the perimeter of each polygon to figure out the length of the missing side (X). (Hint: Subtract the sum of the sides you *do* know from the total perimeter and see what is left over.)

1

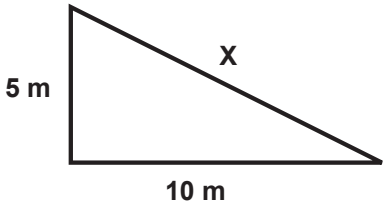

Perimeter = 26 m

X = 26 - (5 + 10)

X = 26 - 15

X = 11 m

2

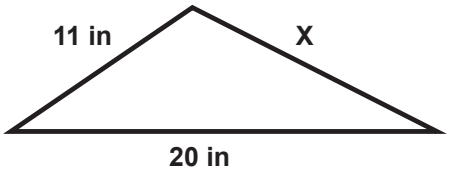

Perimeter = 44 in

3

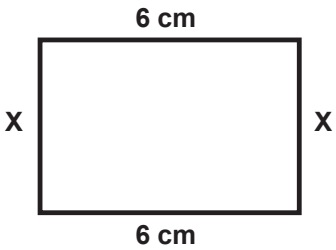

Perimeter = 20 cm

4

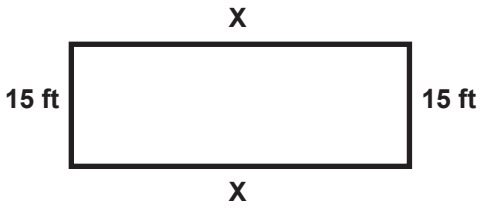

Perimeter = 114 ft

5

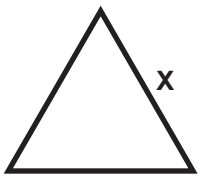

This equilateral triangle has a perimeter of 60 mm. What is the length of side X?

6

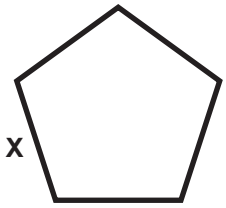

This regular pentagon has a perimeter of 25 km. What is the length of side X?

© 2014 Math Plus Motion, LLC

math Antics Worksheets

Name:

Date:

Perimeter : Missing Information Problems

G-PER 6

Instructions: Find the perimeter of each polygon. (Hint: Use what you *do* know to figure out what you *don't* know.) Remember that you can add up the sides in any order that is easiest for you.

1

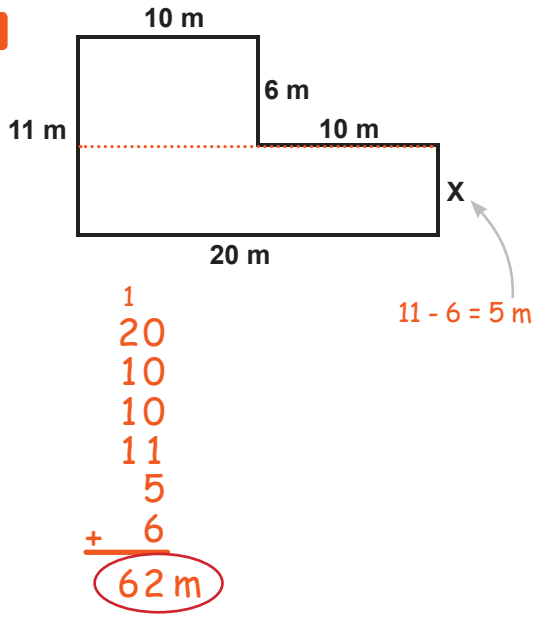

2

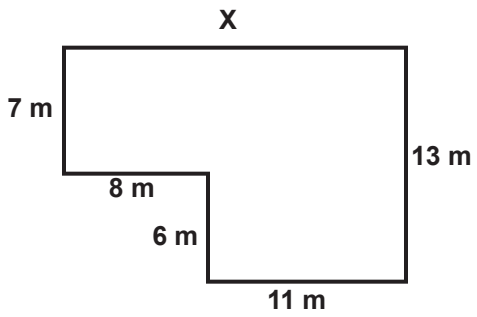

3

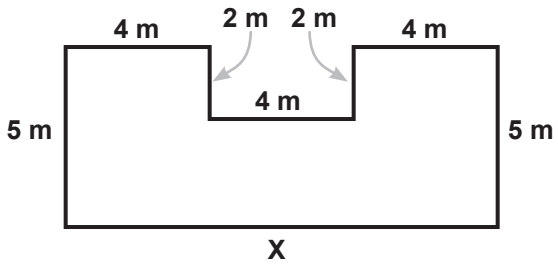

4

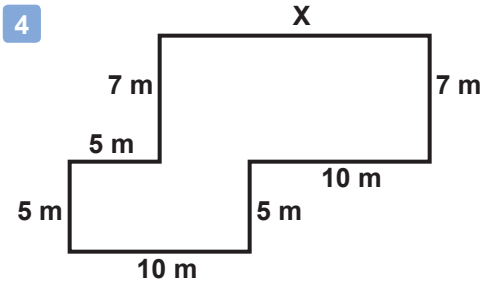

© 2014 Math Plus Motion, LLC