math Antics Worksheets

Name:

Date:

Comparing 'Like' Fractions

F-COM 1

Instructions: Compare these 'like' fractions. Write the greater than (>), less than (<) or equal to (=) sign in the circle provided.

1. $\frac{5}{6}$ > $\frac{3}{6}$
2. $\frac{9}{10}$ ◯ $\frac{9}{10}$
3. $\frac{4}{15}$ ◯ $\frac{5}{15}$
4. $\frac{7}{9}$ ◯ $\frac{8}{9}$
5. $\frac{14}{135}$ ◯ $\frac{60}{135}$
6. $\frac{71}{25}$ ◯ $\frac{17}{25}$
7. $\frac{55}{100}$ ◯ $\frac{35}{100}$
8. $\frac{16}{30}$ ◯ $\frac{8}{30}$
9. $\frac{30}{72}$ ◯ $\frac{30}{72}$
10. $\frac{10}{8}$ ◯ $\frac{8}{8}$
11. $\frac{6}{11}$ ◯ $\frac{12}{11}$
12. $\frac{5}{280}$ ◯ $\frac{2}{280}$
13. $\frac{1}{16}$ ◯ $\frac{2}{16}$
14. $\frac{72}{365}$ ◯ $\frac{72}{365}$
15. $\frac{70}{495}$ ◯ $\frac{75}{495}$
16. $\frac{4}{500}$ ◯ $\frac{44}{500}$
17. $\frac{98}{750}$ ◯ $\frac{99}{750}$
18. $\frac{80}{99}$ ◯ $\frac{64}{99}$

© 2013 Math Plus Motion, LLC

math Antics Worksheets

Name:

Date:

Comparing Fractions by Cross Multiplying

F-COM 2

Instructions: Compare these fractions using the cross multiplying procedure you learned in the video. Write the greater than (>), less than (<) or equal to (=) sign in the circle provided.

1. 15 $\frac{3}{4}$ > $\frac{2}{5}$ 8
2. $\frac{3}{12}$ ◯ $\frac{2}{8}$
3. $\frac{2}{3}$ ◯ $\frac{1}{2}$
4. $\frac{5}{30}$ ◯ $\frac{2}{10}$
5. $\frac{5}{6}$ ◯ $\frac{6}{7}$
6. $\frac{4}{10}$ ◯ $\frac{7}{20}$
7. $\frac{5}{8}$ ◯ $\frac{6}{9}$
8. $\frac{12}{5}$ ◯ $\frac{11}{6}$
9. $\frac{10}{11}$ ◯ $\frac{9}{10}$
10. $\frac{12}{15}$ ◯ $\frac{10}{12}$
11. $\frac{8}{5}$ ◯ $\frac{4}{3}$
12. $\frac{5}{6}$ ◯ $\frac{80}{100}$
13. $\frac{3}{12}$ ◯ $\frac{2}{10}$
14. $\frac{25}{10}$ ◯ $\frac{11}{4}$

© 2013 Math Plus Motion, LLC

math Antics Worksheets

Name:

Date:

Comparing Decimal Numbers

F-COM 3

Review: To compare two decimal numbers, first line up the decimal points. Start by comparing the digits in the biggest number place that is not just zeros. If the digits are the same, move to the next biggest number place (to the right) and compare those digits. Keep doing this until you find that one number has a digit that is greater than the other in the *same number place*. The number with the greatest digit is the greatest (or largest) of the two numbers.

0.1253	0.1253	0.1253	0.1253
0.1271	0.1271	0.1271	0.1271
line up decimal points	biggest digits are the same	next digits are the same also	here, the bottom digit has the greatest value

Instructions: Compare each pair of decimal numbers and circle the one that is greatest.

1	0.17 0.15	2	10.9 10.1	3	0.05 0.001
4	1.025 0.925	5	0.4848 0.4849	6	10.075 10.070
7	0.6475 0.5677	8	0.909 0.999	9	1.250 1.255
10	1.08 0.99	11	0.750 0.850	12	0.5871 0.6879
13	0.125 0.250	14	0.11111 0.11121	15	2.6501 2.6510

© 2013 Math Plus Motion, LLC

math Antics Worksheets

Name: _____

Date: _____

Comparing Fractions by Their Decimal Values

F-COM 4

Instructions: Use a calculator to convert these fractions to decimals. (Round off to 3 decimal places.) Then compare the decimals to see which fraction has the greatest value and circle that fraction.

1 $\frac{12}{15}$ = 0.8

$\frac{7}{8}$ = 0.875

2 $\frac{3}{16}$ = _____

$\frac{5}{32}$ = _____

3 $\frac{11}{13}$ = _____

$\frac{14}{17}$ = _____

4 $\frac{9}{20}$ = _____

$\frac{10}{22}$ = _____

5 $\frac{11}{25}$ = _____

$\frac{7}{15}$ = _____

6 $\frac{33}{9}$ = _____

$\frac{22}{7}$ = _____

7 $\frac{12}{5}$ = _____

$\frac{15}{7}$ = _____

8 $\frac{18}{55}$ = _____

$\frac{40}{112}$ = _____

9 $\frac{2}{77}$ = _____

$\frac{1}{35}$ = _____

10 $\frac{6}{125}$ = _____

$\frac{3}{65}$ = _____

11 $\frac{5}{39}$ = _____

$\frac{20}{151}$ = _____

12 $\frac{42}{45}$ = _____

$\frac{85}{91}$ = _____

© 2013 Math Plus Motion, LLC

math Antics Exercises

Name:

Date:

Comparing Fractions

1 Compare these fractions:

$$\frac{7}{16} \bigcirc \frac{9}{16}$$

2 Compare these fractions:

$$\frac{3}{20} \bigcirc \frac{2}{20}$$

3 Compare these fractions:

$$\frac{5}{6} \bigcirc \frac{7}{8}$$

4 Compare these fractions:

$$\frac{3}{4} \bigcirc \frac{9}{12}$$

5 Compare these fractions:

$$\frac{8}{11} \bigcirc \frac{3}{5}$$

6 Compare these fractions:

$$\frac{4}{10} \bigcirc \frac{5}{12}$$

7 Compare these fractions:

$$\frac{8}{23} \bigcirc \frac{5}{17}$$

8 Compare these fractions:

$$\frac{5}{16} \bigcirc \frac{20}{64}$$

9 Convert to decimals to compare:

$$\frac{2}{17} \bigcirc \frac{3}{19}$$

_____ _____

10 Convert to decimals to compare:

$$\frac{7}{32} \bigcirc \frac{5}{29}$$

_____ _____

© 2013 Math Plus Motion, LLC

math Antics Worksheets

Name:

Date:

Comparing 'Like' Fractions

F-COM 1

Instructions: Compare these 'like' fractions. Write the greater than (>), less than (<) or equal to (=) sign in the circle provided.

1. $\frac{5}{6} > \frac{3}{6}$
2. $\frac{9}{10} = \frac{9}{10}$
3. $\frac{4}{15} < \frac{5}{15}$
4. $\frac{7}{9} < \frac{8}{9}$
5. $\frac{14}{135} < \frac{60}{135}$
6. $\frac{71}{25} > \frac{17}{25}$
7. $\frac{55}{100} > \frac{35}{100}$
8. $\frac{16}{30} > \frac{8}{30}$
9. $\frac{30}{72} = \frac{30}{72}$
10. $\frac{10}{8} > \frac{8}{8}$
11. $\frac{6}{11} < \frac{12}{11}$
12. $\frac{5}{280} > \frac{2}{280}$
13. $\frac{1}{16} < \frac{2}{16}$
14. $\frac{72}{365} = \frac{72}{365}$
15. $\frac{70}{495} < \frac{75}{495}$
16. $\frac{4}{500} < \frac{44}{500}$
17. $\frac{98}{750} < \frac{99}{750}$
18. $\frac{80}{99} > \frac{64}{99}$

© 2013 Math Plus Motion, LLC

math Antics Worksheets

Name:

Date:

Comparing Fractions by Cross Multiplying

F-COM 2

Instructions: Compare these fractions using the cross multiplying procedure you learned in the video. Write the greater than (>), less than (<) or equal to (=) sign in the circle provided.

1. 15 $\frac{3}{4}$ > $\frac{2}{5}$ 8

2. 24 $\frac{3}{12}$ = $\frac{2}{8}$ 24

3. 4 $\frac{2}{3}$ > $\frac{1}{2}$ 3

4. 50 $\frac{5}{30}$ < $\frac{2}{10}$ 60

5. 35 $\frac{5}{6}$ < $\frac{6}{7}$ 36

6. 80 $\frac{4}{10}$ > $\frac{7}{20}$ 70

7. 45 $\frac{5}{8}$ < $\frac{6}{9}$ 48

8. 72 $\frac{12}{5}$ > $\frac{11}{6}$ 55

9. 100 $\frac{10}{11}$ > $\frac{9}{10}$ 99

10. 144 $\frac{12}{15}$ < $\frac{10}{12}$ 150

11. 24 $\frac{8}{5}$ > $\frac{4}{3}$ 20

12. 500 $\frac{5}{6}$ > $\frac{80}{100}$ 480

13. 30 $\frac{3}{12}$ > $\frac{2}{10}$ 24

14. 100 $\frac{25}{10}$ < $\frac{11}{4}$ 110

© 2013 Math Plus Motion, LLC

math Antics Worksheets

Name:

Date:

Comparing Decimal Numbers

F-COM 3

Review: To compare two decimal numbers, first line up the decimal points. Start by comparing the digits in the biggest number place that is not just zeros. If the digits are the same, move to the next biggest number place (to the right) and compare those digits. Keep doing this until you find that one number has a digit that is greater than the other in the *same number place*. The number with the greatest digit is the greatest (or largest) of the two numbers.

0.1253	0.1253	0.1253	0.1253
0.1271	0.1271	0.1271	0.1271
line up decimal points	biggest digits are the same	next digits are the same also	here, the bottom digit has the greatest value

Instructions: Compare each pair of decimal numbers and circle the one that is greatest.

1	0.17	2	10.9	3	0.05
	0.15		10.1		0.001
4	1.025	5	0.4848	6	10.075
	0.925		0.4849		10.070
7	0.6475	8	0.909	9	1.250
	0.5677		0.999		1.255
10	1.08	11	0.750	12	0.5871
	0.99		0.850		0.6879
13	0.125	14	0.11111	15	2.6501
	0.250		0.11121		2.6510

© 2013 Math Plus Motion, LLC

math Antics Worksheets

Name:

Date:

Comparing Fractions by Their Decimal Values

F-COM 4

Instructions: Use a calculator to convert these fractions to decimals. (Round off to 3 decimal places.) Then compare the decimals to see which fraction has the greatest value and circle that fraction.

1. $\frac{12}{15}$ = 0.8
   $\frac{7}{8}$ = 0.875

2. $\frac{3}{16}$ = 0.188
   $\frac{5}{32}$ = 0.156

3. $\frac{11}{13}$ = 0.846
   $\frac{14}{17}$ = 0.824

4. $\frac{9}{20}$ = 0.45
   $\frac{10}{22}$ = 0.455

5. $\frac{11}{25}$ = 0.44
   $\frac{7}{15}$ = 0.467

6. $\frac{33}{9}$ = 3.667
   $\frac{22}{7}$ = 3.143

7. $\frac{12}{5}$ = 2.4
   $\frac{15}{7}$ = 2.143

8. $\frac{18}{55}$ = 0.327
   $\frac{40}{112}$ = 0.357

9. $\frac{2}{77}$ = 0.026
   $\frac{1}{35}$ = 0.029

10. $\frac{6}{125}$ = 0.048
    $\frac{3}{65}$ = 0.046

11. $\frac{5}{39}$ = 0.128
    $\frac{20}{151}$ = 0.132

12. $\frac{42}{45}$ = 0.933
    $\frac{85}{91}$ = 0.934

© 2013 Math Plus Motion, LLC

math Antics Exercises

Name:

Date:

Comparing Fractions

1 Compare these fractions:

$$\frac{7}{16} < \frac{9}{16}$$

2 Compare these fractions:

$$\frac{3}{20} > \frac{2}{20}$$

3 Compare these fractions:

40 42

$$\frac{5}{6} < \frac{7}{8}$$

4 Compare these fractions:

36 36

$$\frac{3}{4} = \frac{9}{12}$$

5 Compare these fractions:

40 33

$$\frac{8}{11} > \frac{3}{5}$$

6 Compare these fractions:

48 50

$$\frac{4}{10} < \frac{5}{12}$$

7 Compare these fractions:

OK

136 115

$$\frac{8}{23} > \frac{5}{17}$$

8 Compare these fractions:

OK

320 320

$$\frac{5}{16} = \frac{20}{64}$$

9 Convert to decimals to compare:

OK

$$\frac{2}{17} < \frac{3}{19}$$

0.118 0.158

10 Convert to decimals to compare:

OK

$$\frac{7}{32} > \frac{5}{29}$$

0.219 0.172

See Video for step-by-step solutions to each problem.

© 2013 Math Plus Motion, LLC